Name:_____ Date:_____

1.

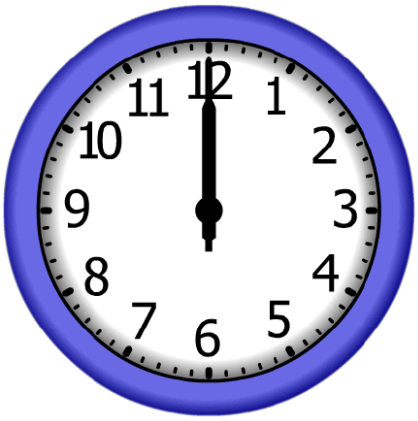

Start Time

Elapsed Time: 4:00

End Time? _____

2.

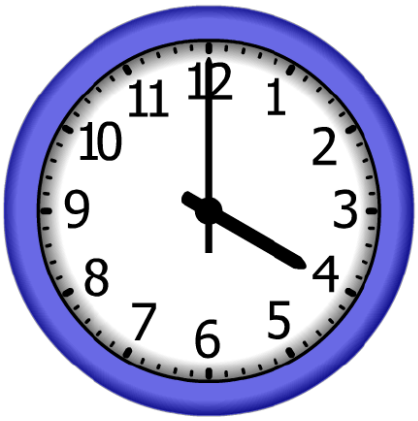

Start Time

Elapsed Time: 7:00

End Time? _____

3.

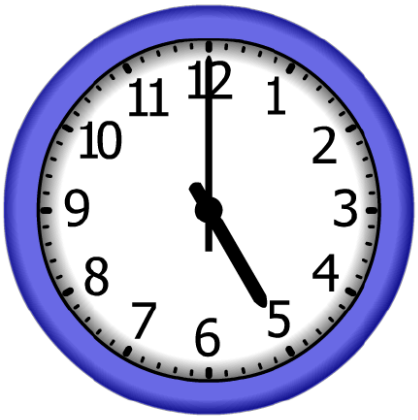

Start Time

Elapsed Time: 9:00

End Time? _____

Compliments of www.mathnook.com

ANSWER KEY

1.

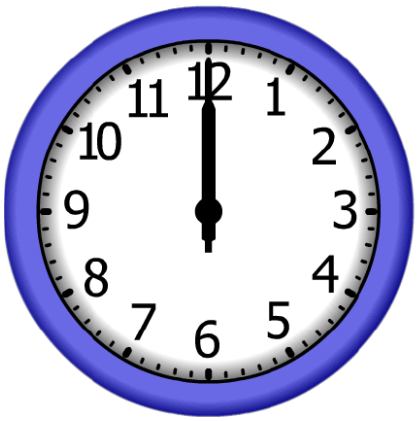

Start Time

Elapsed Time

4:00

End Time?

4:00

2.

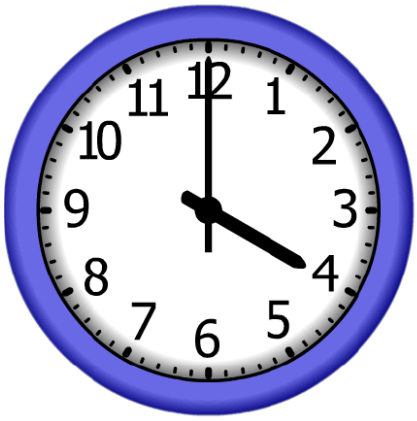

Start Time

Elapsed Time

7:00

End Time?

11:00

3.

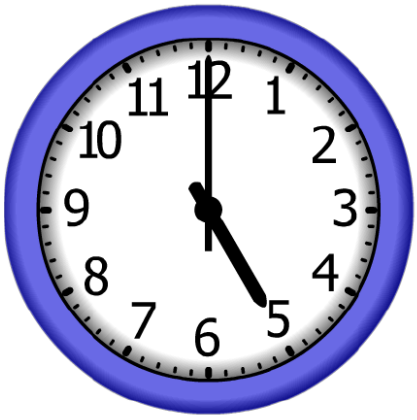

Start Time

Elapsed Time

9:00

End Time?

2:00

Compliments of www.mathnook.com