Name:_____ Date:_____

4.

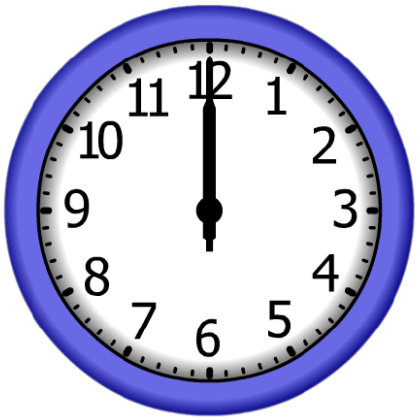

End Time

Start Time?

Elapsed Time

4:00

5.

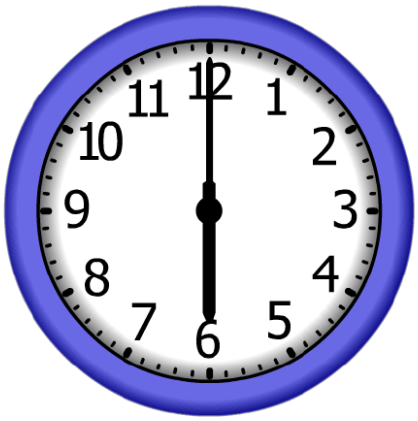

End Time

Start Time?

Elapsed Time

2:00

6.

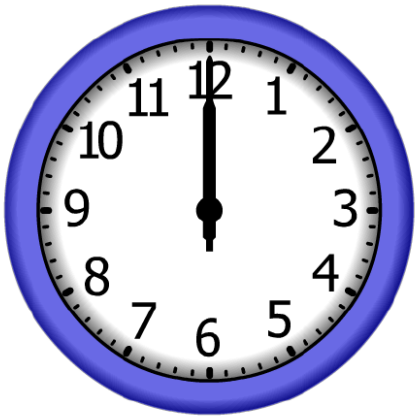

End Time

Start Time?

Elapsed Time

5:00

Compliments of www.mathnook.com

ANSWER KEY

4.

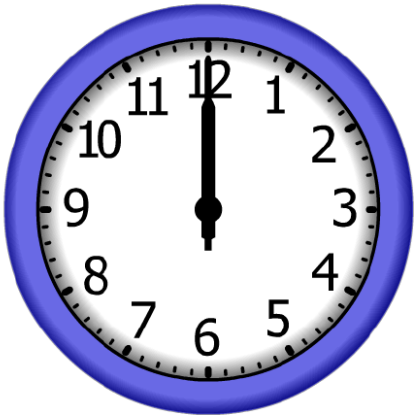

End Time

Start Time?

8:00

Elapsed Time

4:00

5.

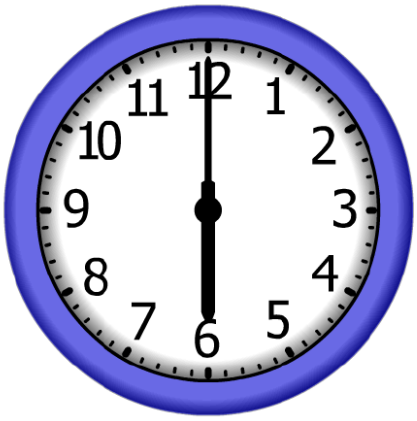

End Time

Start Time?

4:00

Elapsed Time

2:00

6.

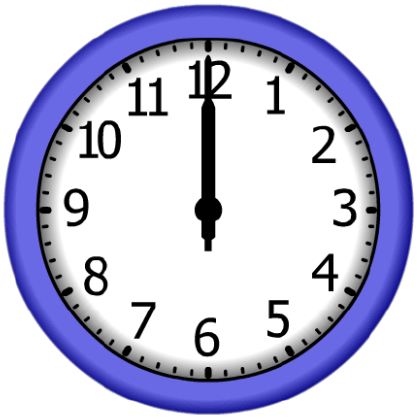

End Time

Start Time?

7:00

Elapsed Time

5:00

Compliments of www.mathnook.com