Name:_____ Date:_____

4.

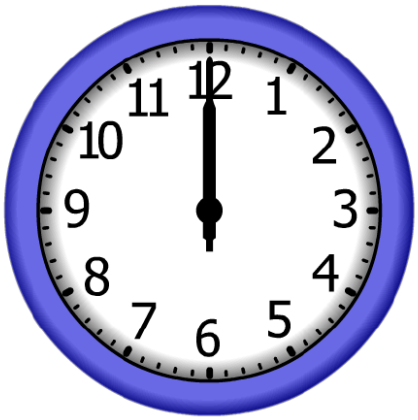

End Time

Start Time? [ ]

Elapsed Time **10:00**

5.

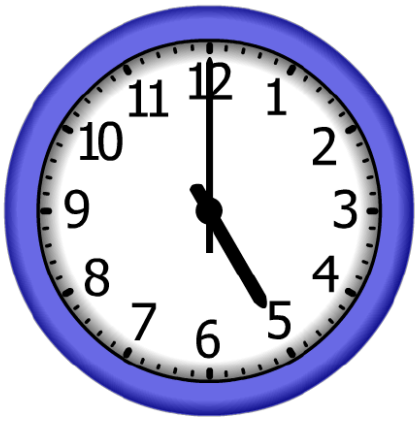

End Time

Start Time? [ ]

Elapsed Time **5:00**

6.

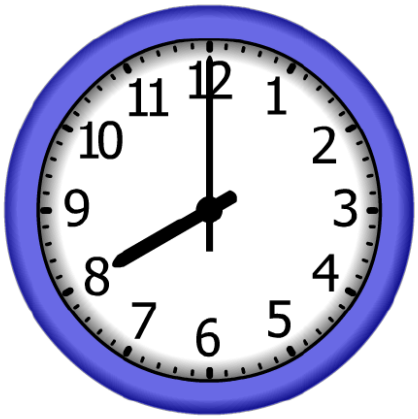

End Time

Start Time? [ ]

Elapsed Time **2:00**

Compliments of www.mathnook.com

ANSWER KEY

4.

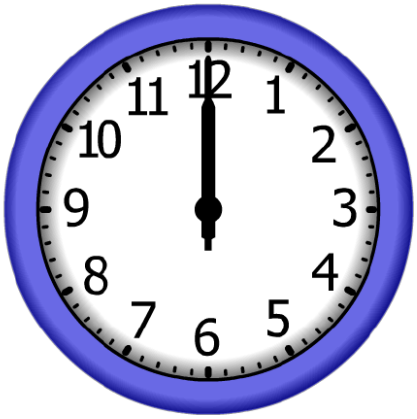

End Time

Start Time?

2:00

Elapsed Time

10:00

5.

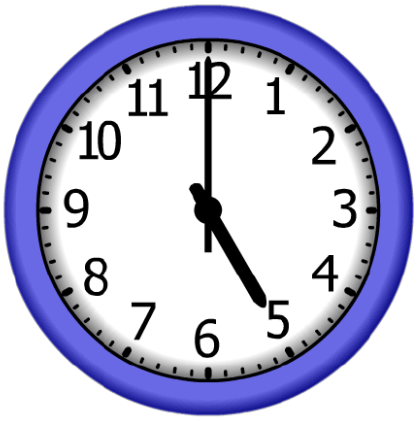

End Time

Start Time?

12:00

Elapsed Time

5:00

6.

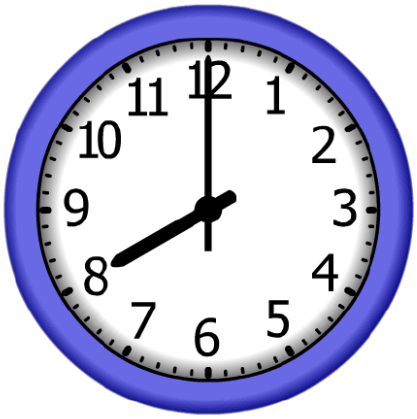

End Time

Start Time?

6:00

Elapsed Time

2:00

Compliments of www.mathnook.com