Name:_____ Date:_____

4.

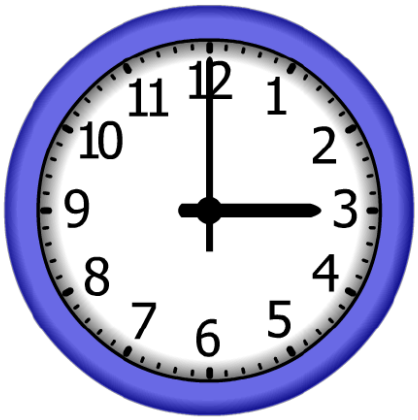

End Time

Start Time?

Elapsed Time

3:00

5.

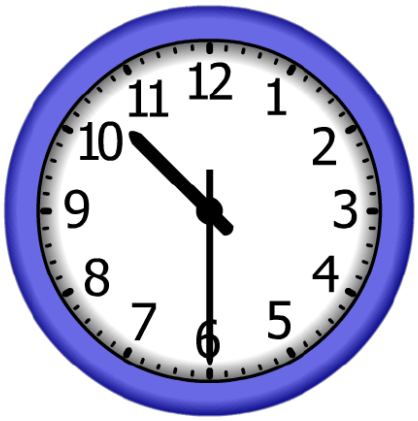

End Time

Start Time?

Elapsed Time

9:00

6.

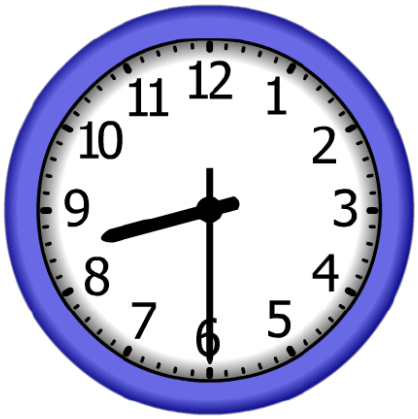

End Time

Start Time?

Elapsed Time

7:00

Compliments of www.mathnook.com

ANSWER KEY

4.

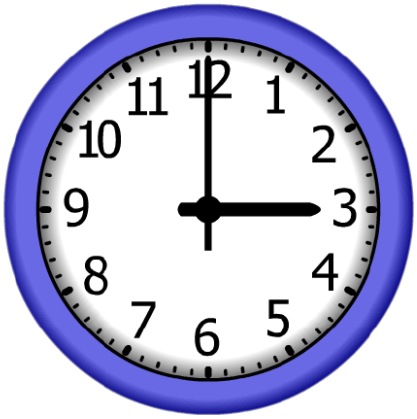

End Time

Start Time?

12:00

Elapsed Time

3:00

5.

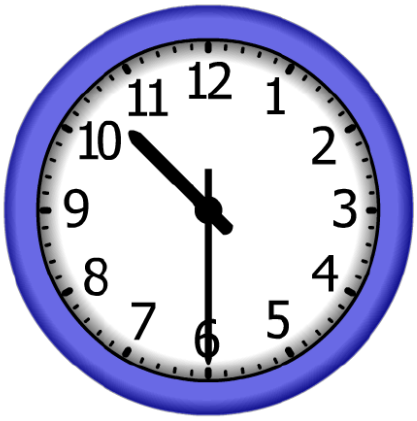

End Time

Start Time?

1:30

Elapsed Time

9:00

6.

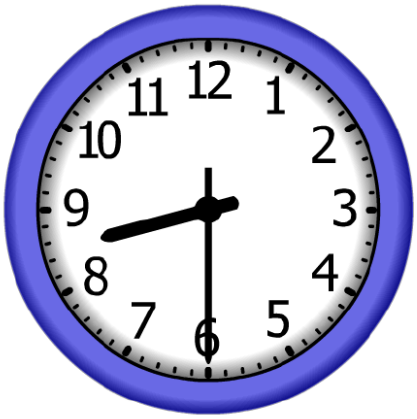

End Time

Start Time?

1:30

Elapsed Time

7:00

Compliments of www.mathnook.com