Name:_____ Date:_____

# Reading a Tape Measure

1. 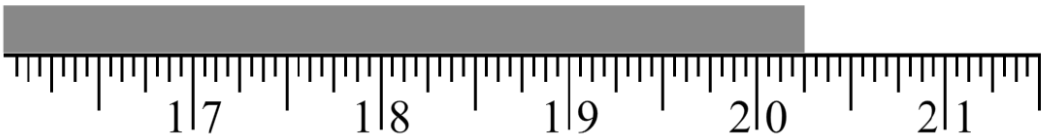

_____

2. 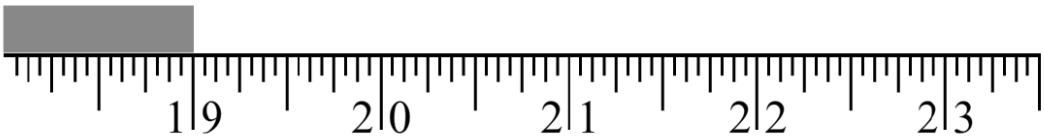

_____

3. 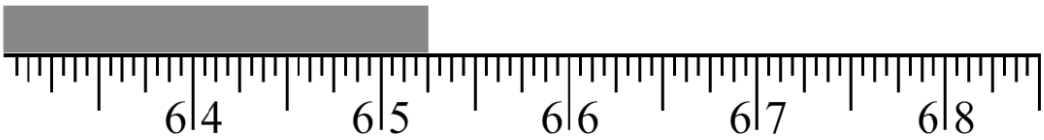

_____

4. 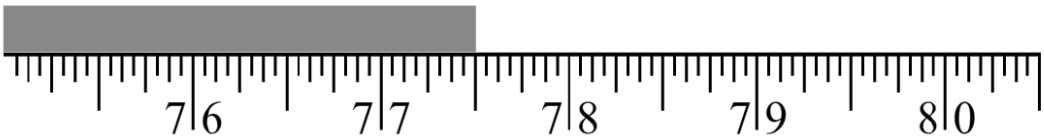

_____

5. 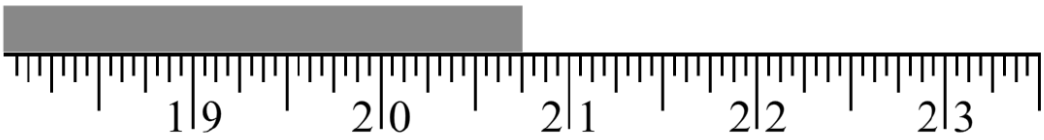

_____

6. 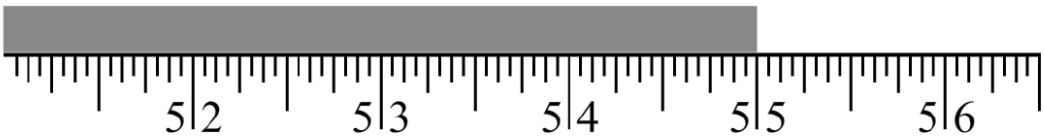

_____

7. 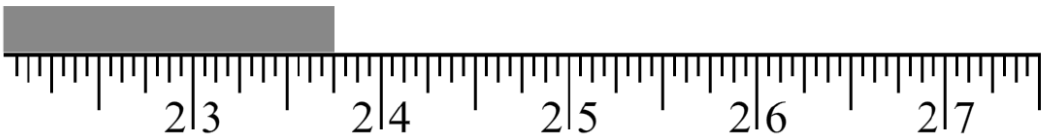

_____

8. 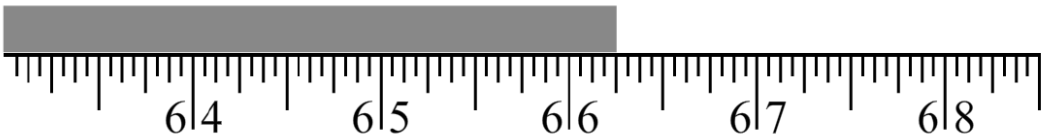

_____

# Answer Key

## Reading a Tape Measure

1. 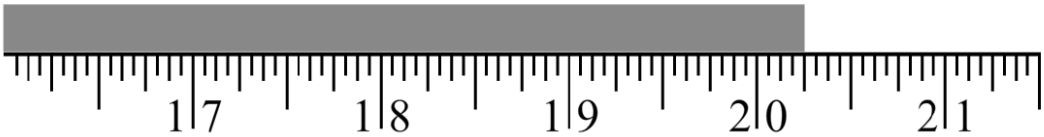


**1 ft 8 $\frac{1}{4}$ in**

2. 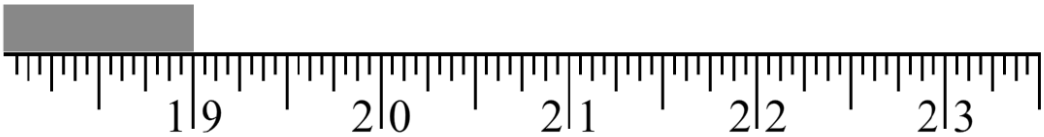


**1 ft 7 in**

3. 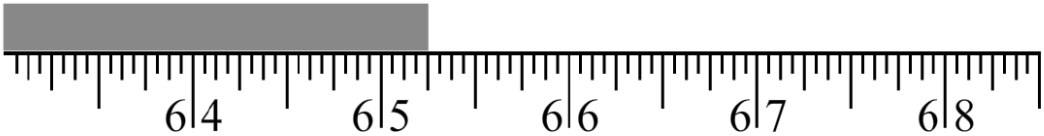


**5 ft 5 $\frac{1}{4}$ in**

4. 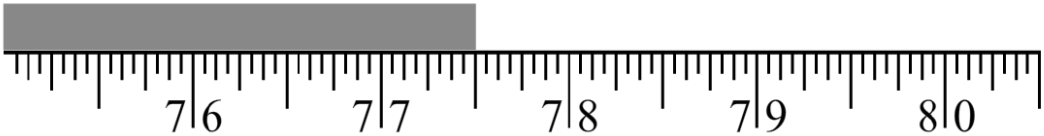


**6 ft 5 $\frac{1}{2}$ in**

5. 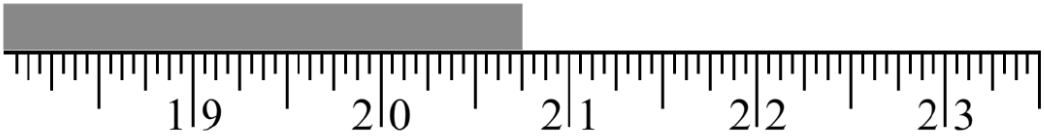


**1 ft 8 $\frac{3}{4}$ in**

6. 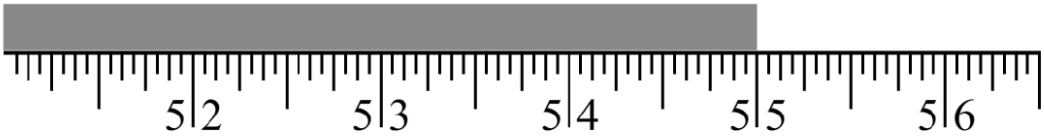


**4 ft 7 in**

7. 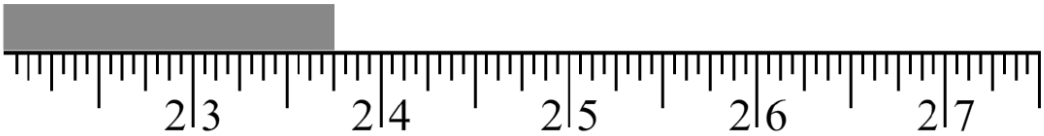


**1 ft 11 $\frac{3}{4}$ in**

8. 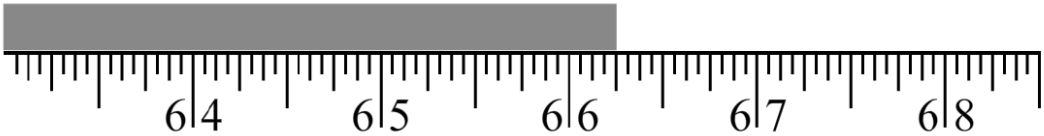


**5 ft 6 $\frac{1}{4}$ in**